Count the feet and fill in the blanks

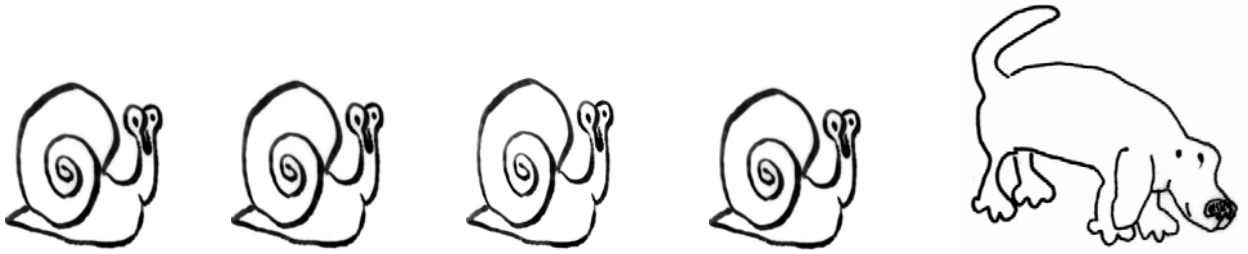

___ + ___ + ___ + ___ = _____

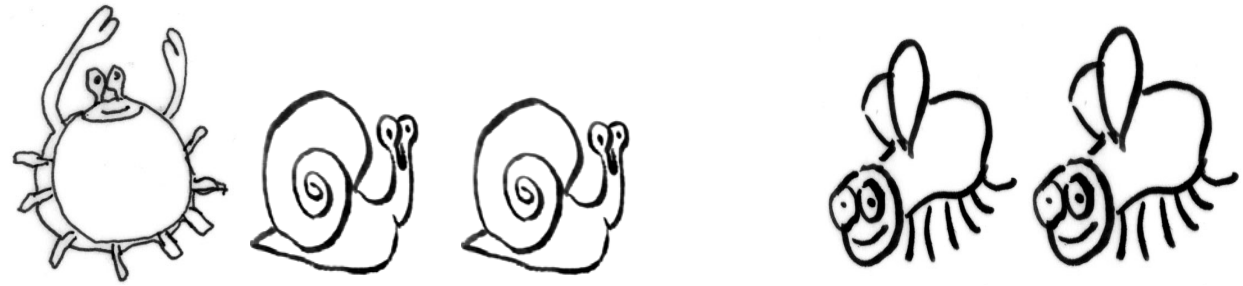

_____ + ___ + ____ = _____

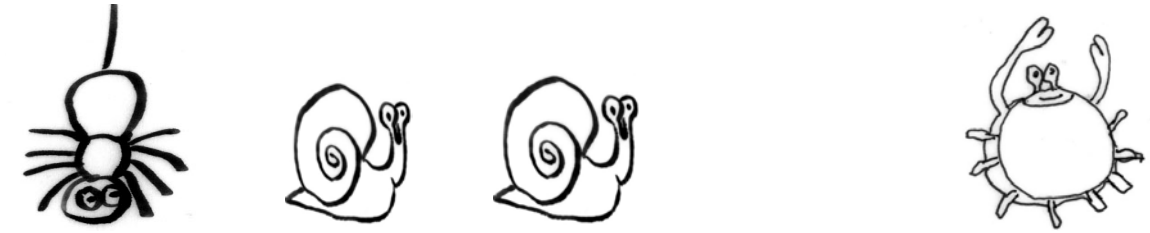

___ + ___ + ___ = _____

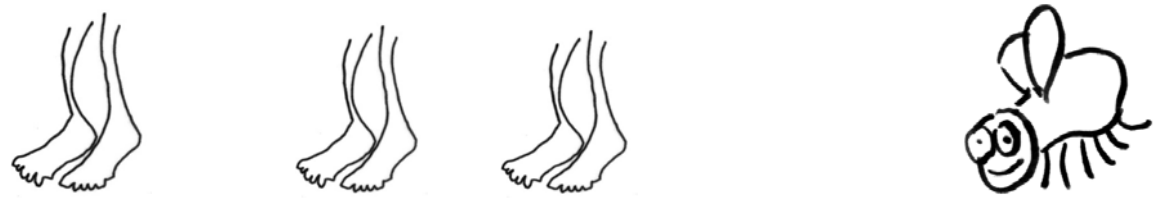

___ + ___ + ___ = _____